READY, SET, GO! Name Period Date

## READY

Topic: Find the point of intersection for two lines by looking at the table.
**Fill in the table of values for each of the linear functions. Then circle the point of intersection of the two lines in each table.**

1. $f(x) = 3x - 5$ $\quad g(x) = x + 1$

| $x$ | $f(x)$ |
|---|---|
| 0 | |
| 1 | |
| 2 | |
| 3 | |
| 4 | |

| $x$ | $g(x)$ |
|---|---|
| 0 | |
| 1 | |
| 2 | |
| 3 | |
| 4 | |

2. $f(x) = x + 2$ $\quad g(x) = 2x$

| $x$ | $f(x)$ |
|---|---|
| | |
| | |
| | |
| | |
| | |

| $x$ | $g(x)$ |
|---|---|
| | |
| | |
| | |
| | |
| | |

3. $f(x) = 3x - 4$ $\quad g(x) = -2x + 6$

| $x$ | $f(x)$ |
|---|---|
| 1 | |
| 2 | |
| 3 | |
| 4 | |
| 5 | |

| $x$ | $g(x)$ |
|---|---|
| 1 | |
| 2 | |
| 3 | |
| 4 | |
| 5 | |

4. $f(x) = 4x - 9$ $\quad g(x) = 2x + 1$

| $x$ | $f(x)$ |
|---|---|
| | |
| | |
| | |
| | |
| | |

| $x$ | $g(x)$ |
|---|---|
| | |
| | |
| | |
| | |
| | |

*Mathematics Vision Project*
*Licensed under the Creative Commons Attribution CC BY 4.0*
***mathematicsvisionproject.org***

## *SET*

Topic: Attributes of linear and exponential functions.

**Determine if the statement is true or false. If it is false, explain why.**

5. All linear functions are increasing.

6. Arithmetic sequences are an example of linear functions.

7. Exponential functions have a domain that includes all real numbers.

8. Geometric sequences have a domain that includes all integers.

9. The range for an exponential function includes all real numbers.

10. All linear relationships are functions with a domain and range containing all real numbers.

## *GO*

Topic: Determine the domain of a function from a graphical representation.
**For each graph state the domain of the function. Use interval notation.**

11.

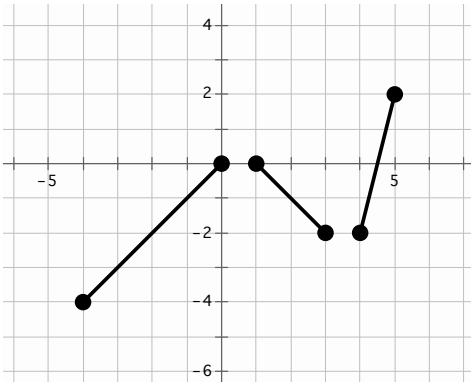


12.

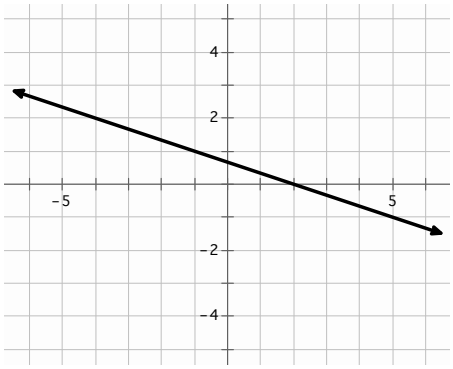


13.

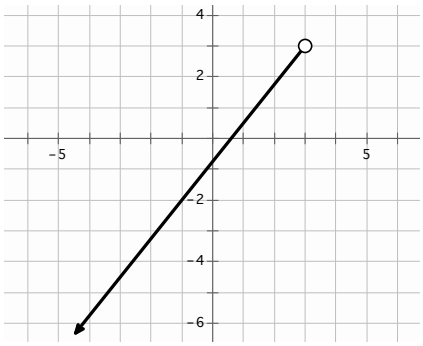


14.

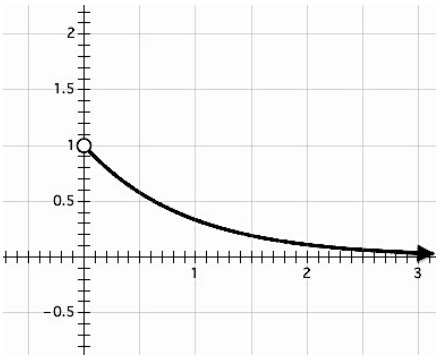



*Licensed under the Creative Commons Attribution CC BY 4.0*